Hippology Slides

- Cloverbuds & Juniors age 8-10 – answer the first 10 slides with a LETTER
- Intermediates and Seniors (younger people if you want to try) – answer the rest of the slides with a word
- EVERYONE – judge the class of horses on the last slide. Answer with the placings in order from first to fourth.

HAVE FUN!

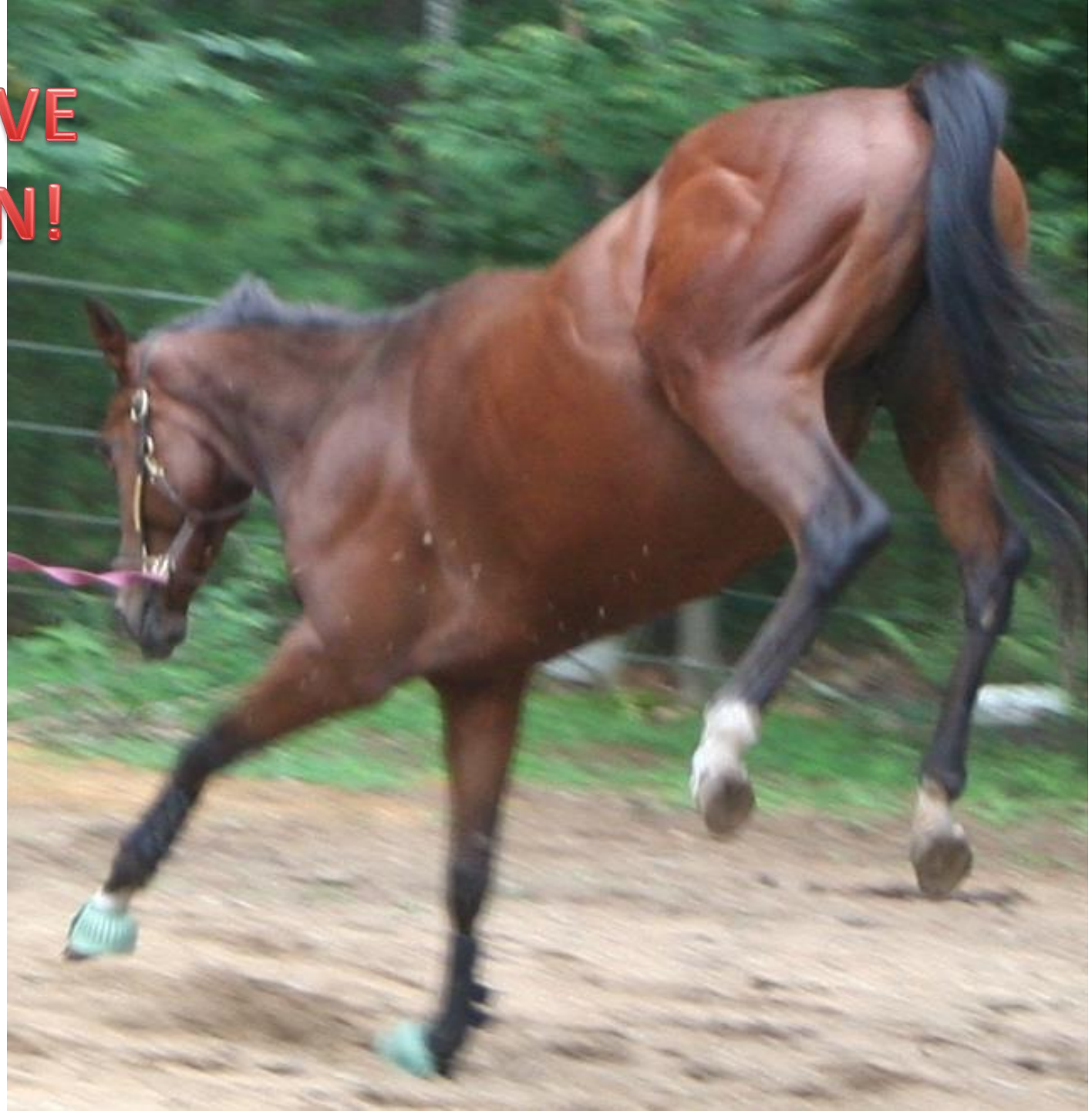

1.

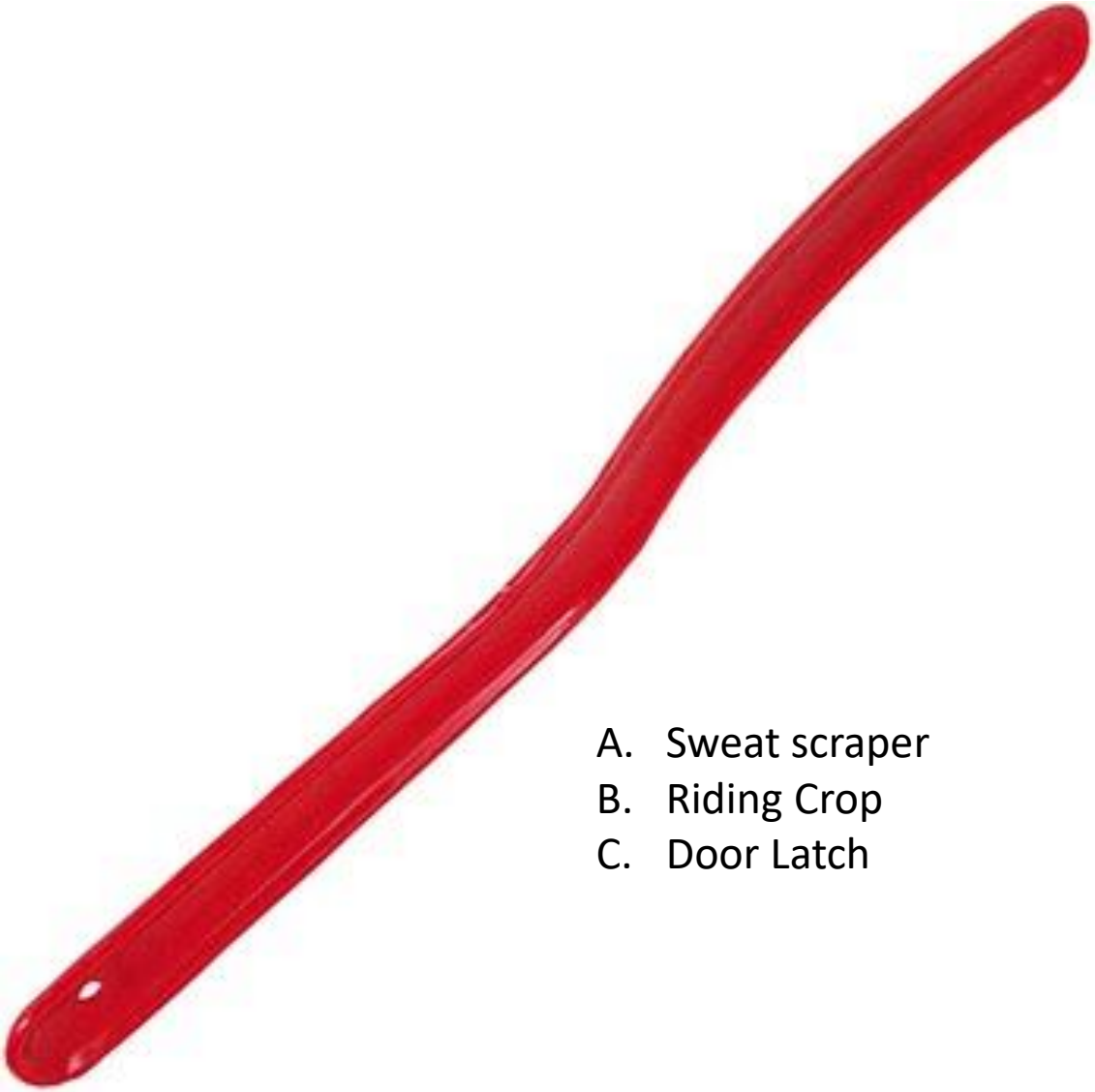

What grooming tool is this?

A. Sweat scraper
B. Riding Crop
C. Door Latch

2. What draft breed is this?

A. Clydesdale
B. Belgian
C. Percheron

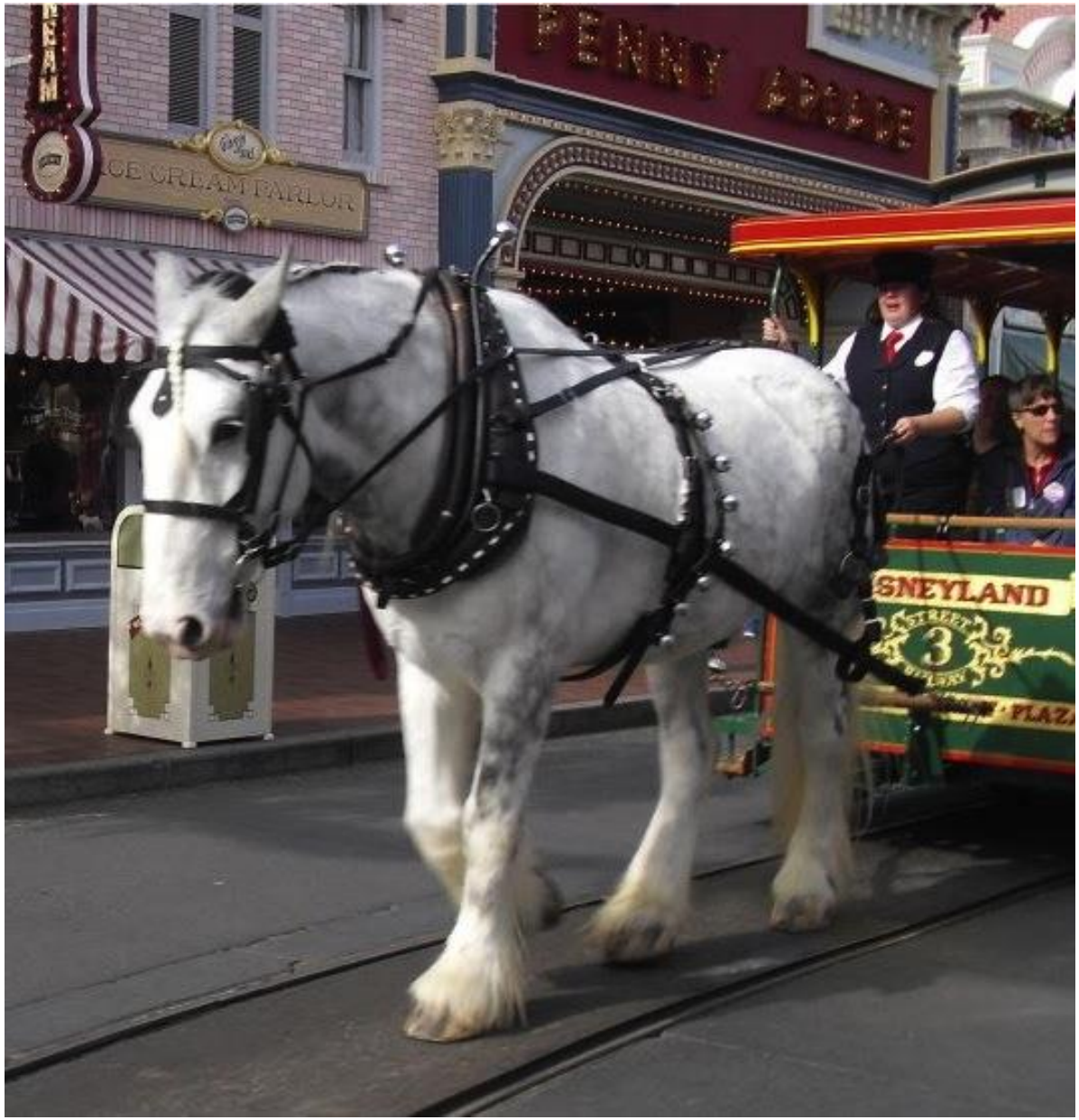

3. During what activity is this protective legwear worn?

A. Exercise
B. Stall Rest
C. Shipping

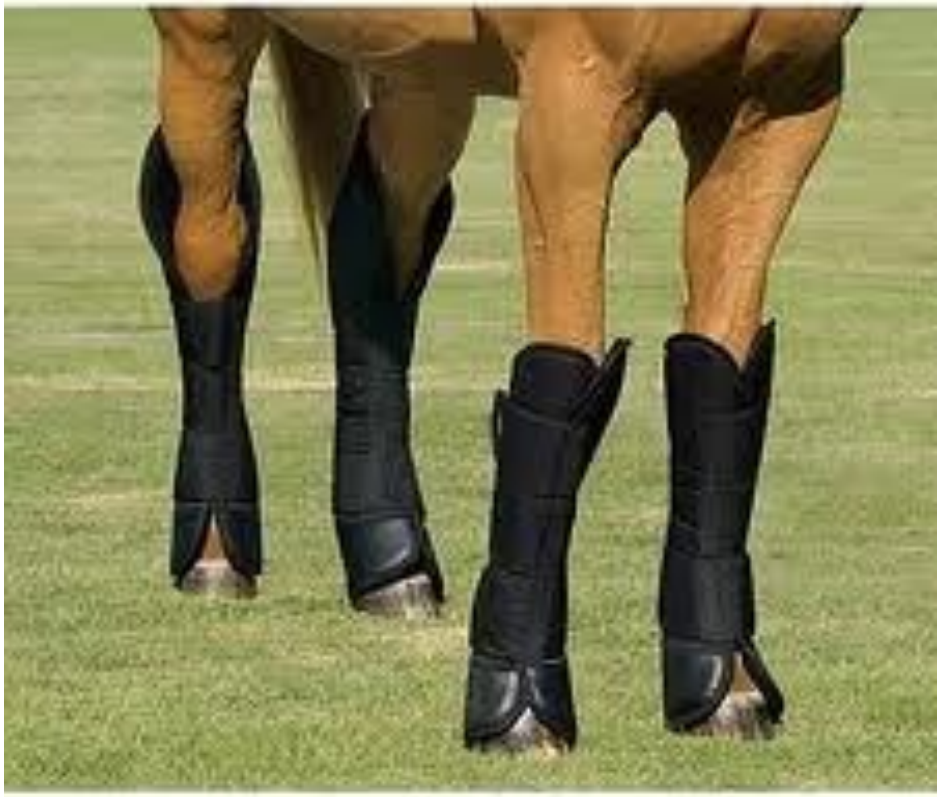

4. Name the saddle part indicated by the arrows.

A. Fender
B. Stirrup
C. Panel

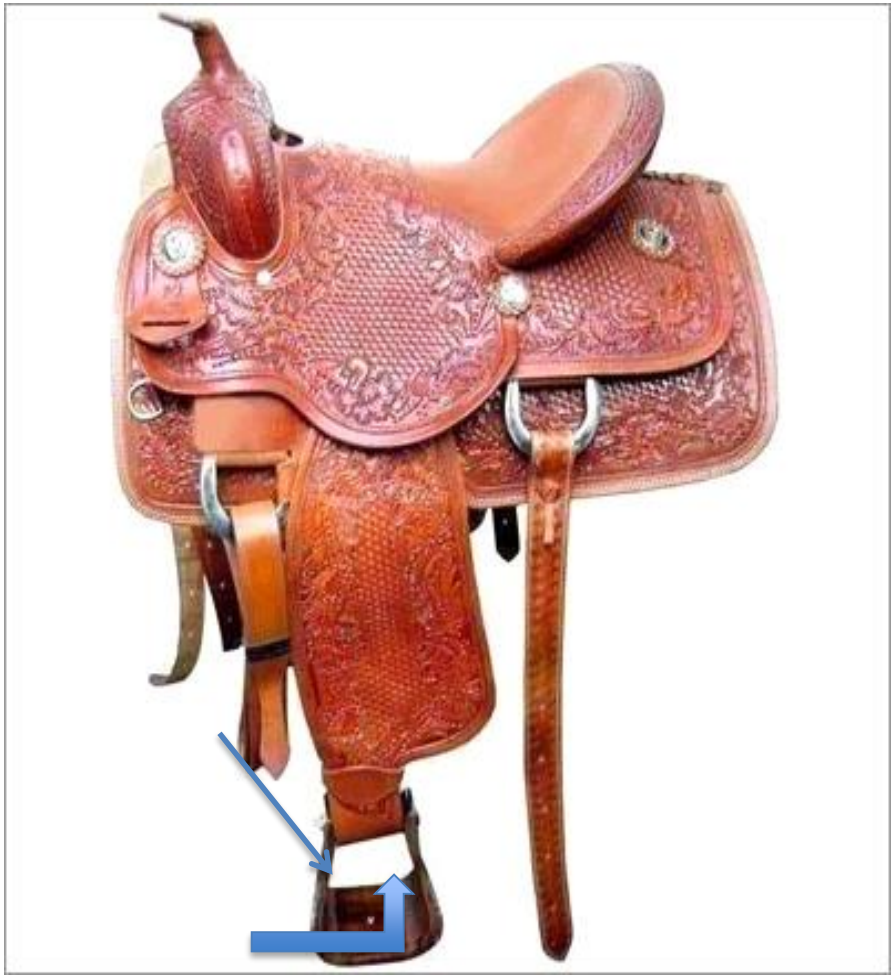

5. What leg part is this?

A. Cannon
B. Pastern
C. Stifle

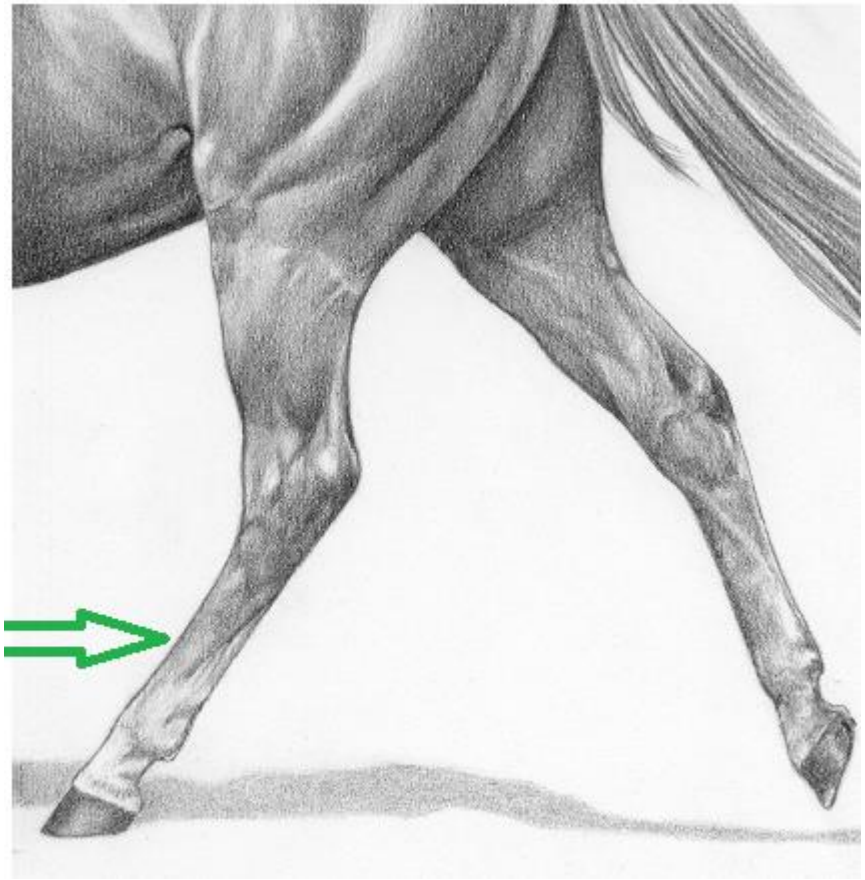

6.

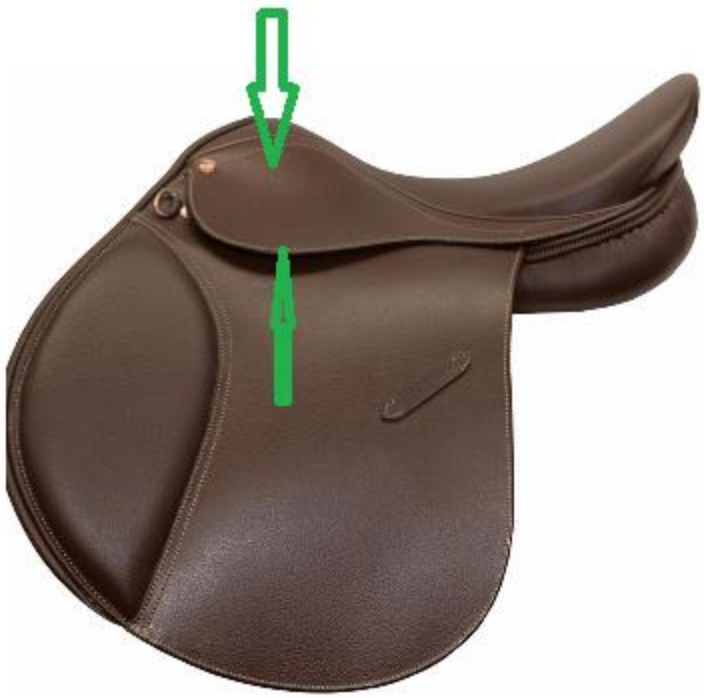

The arrows point to what saddle part?

A. Skirt
B. Panel
C. Flap

7.

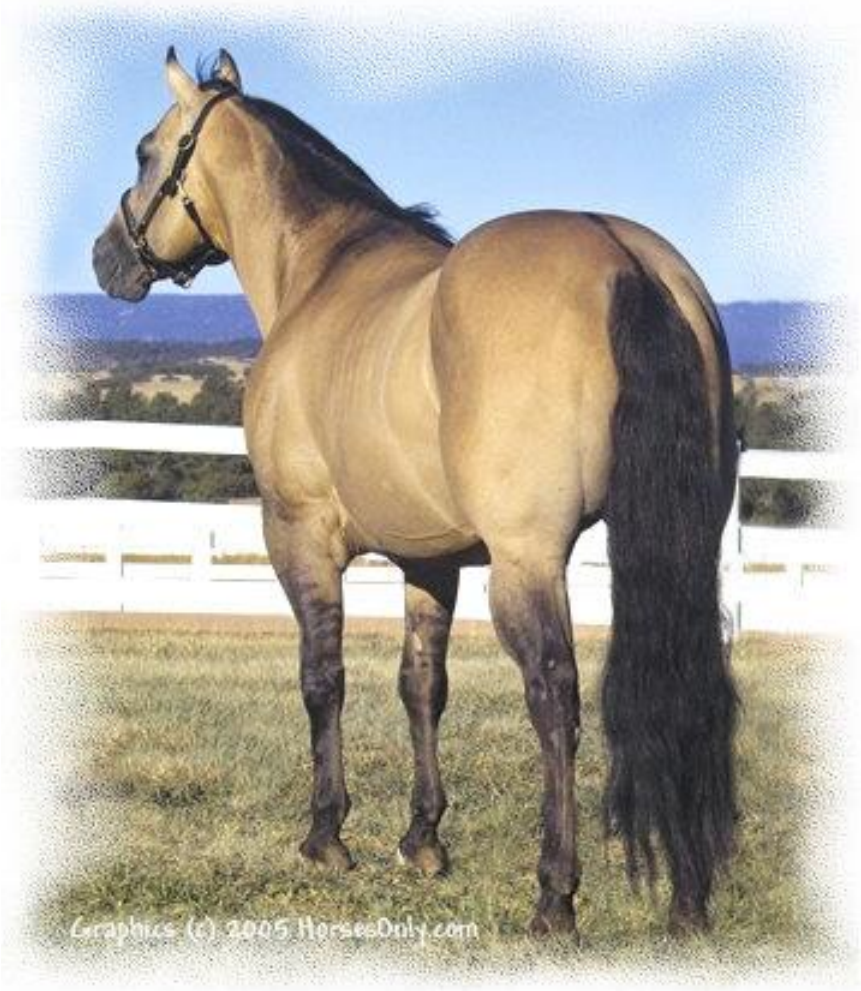

What color is this horse?

A. Bay
B. Brown
C. Dun

8.

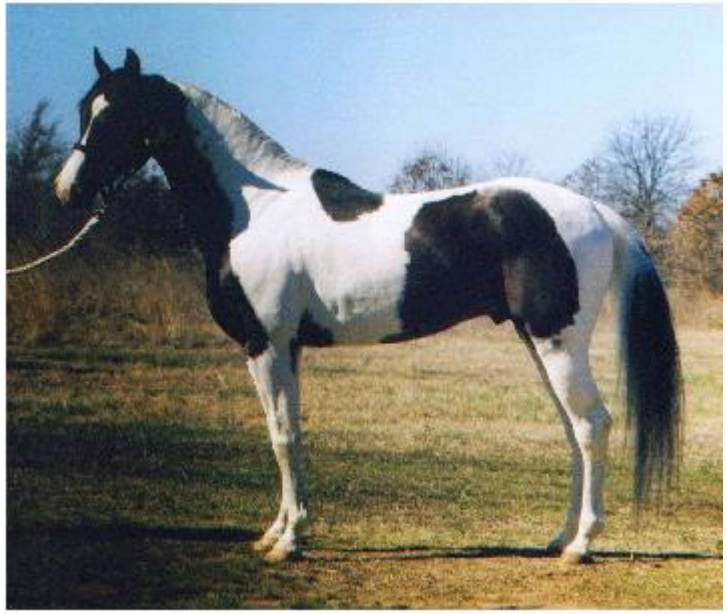

What color breed is this horse?

A. Appaloosa
B. Buckskin
C. Pinto

9.

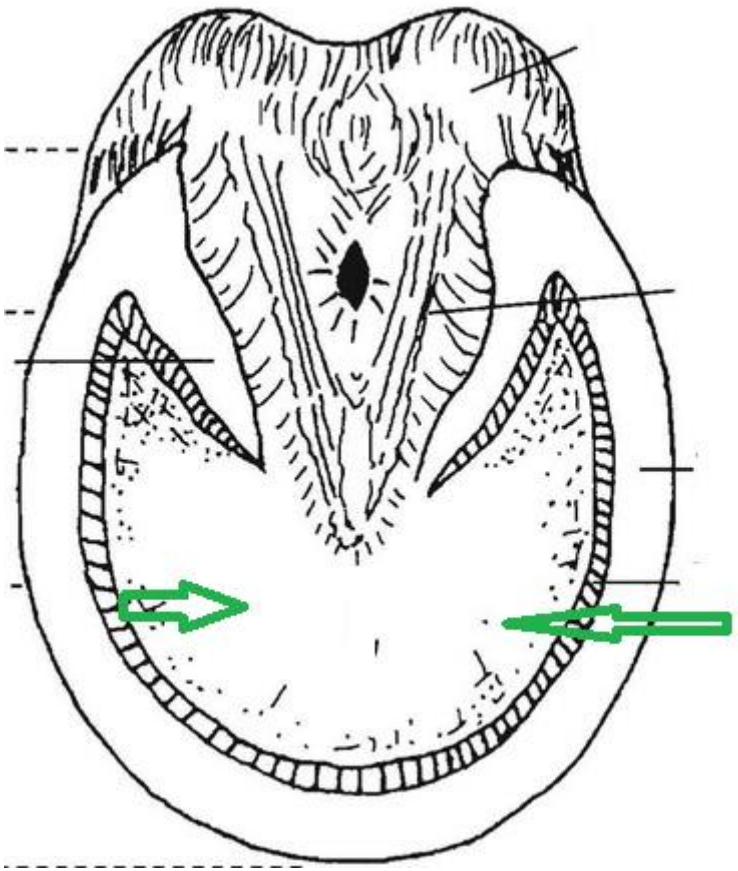

Name the hoof part between the arrows?

A. Sole
B. Quarter
C. Frog

10.

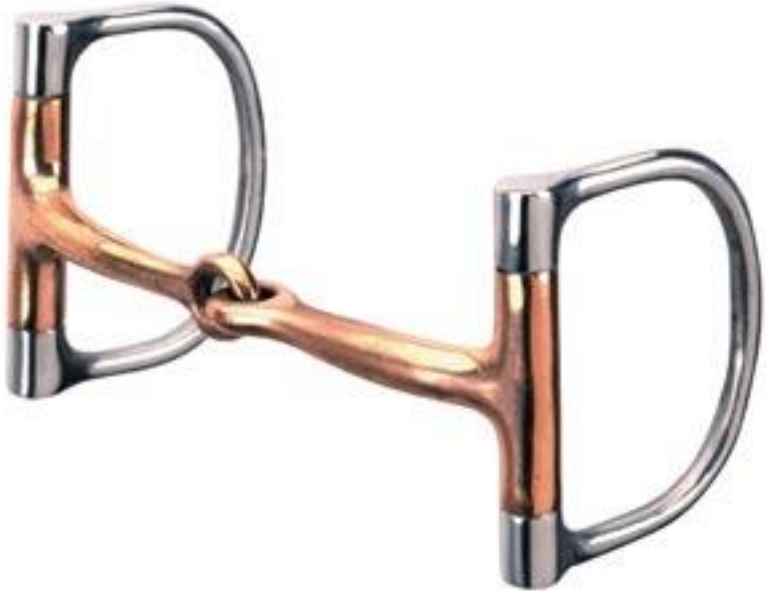

What kind of bit is this?

A. Snaffle
B. Curb
C. Spade

Intermediates and Seniors Continue

- Younger members, continue if you want. The next slides are harder. Answer with a word.

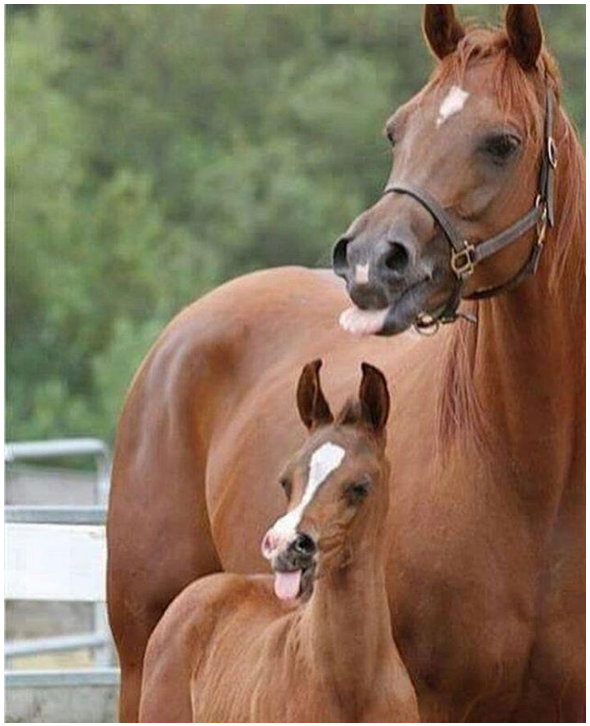

11.

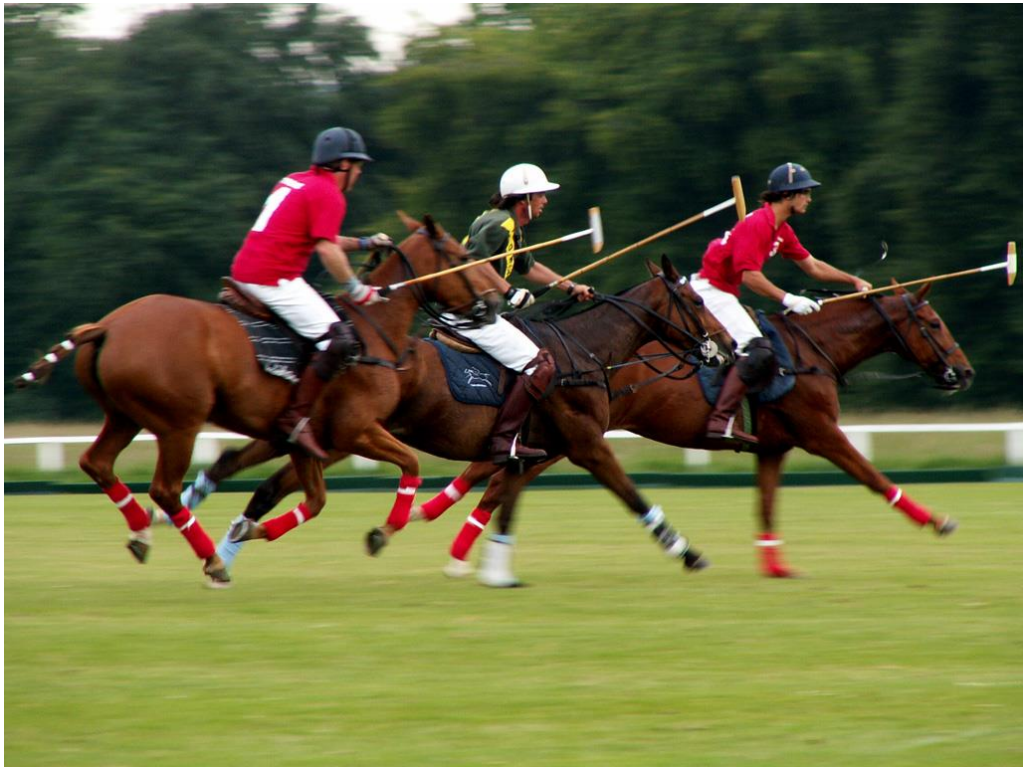

What team horse sport is this?

12.

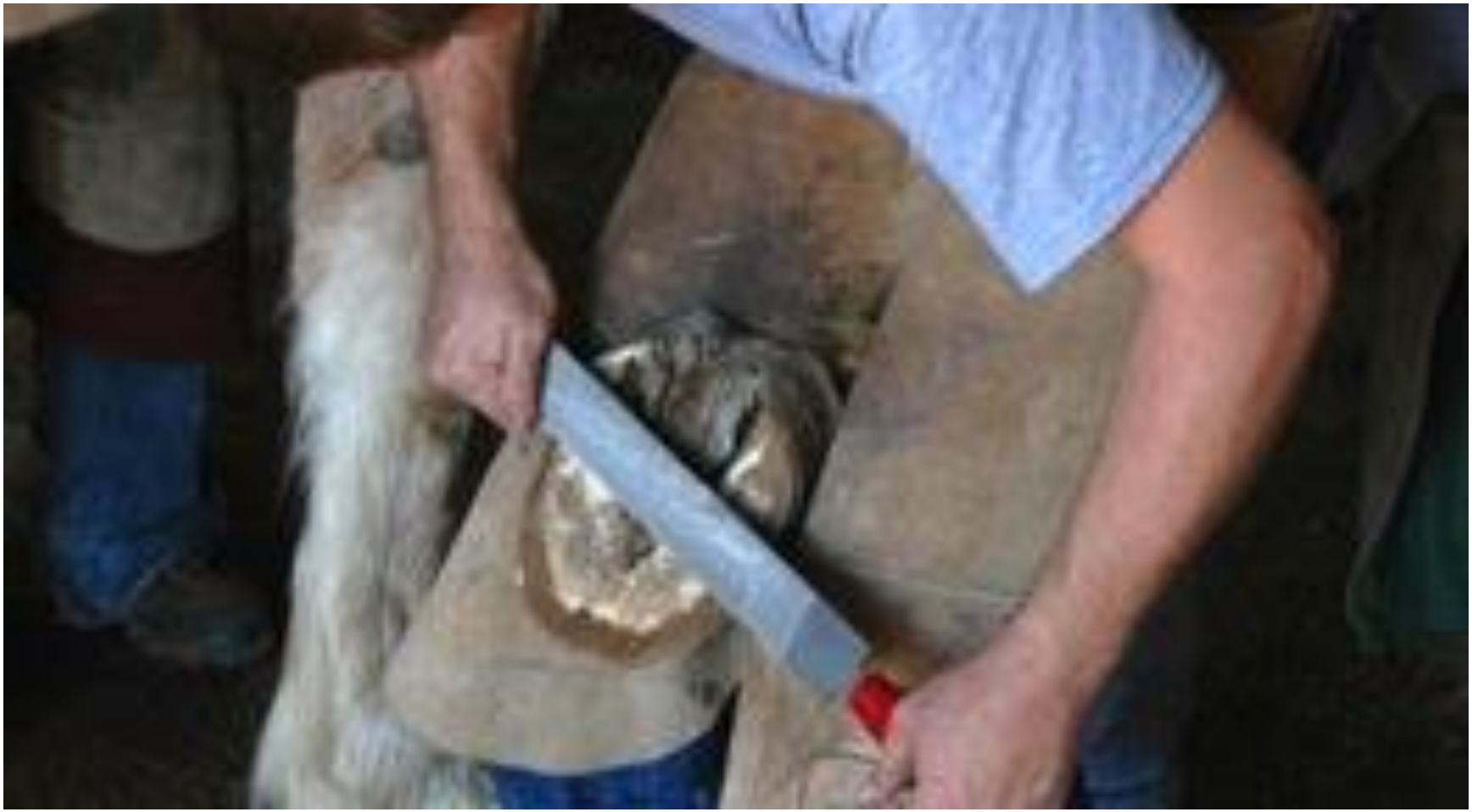

What tool is this farrier using?

13.

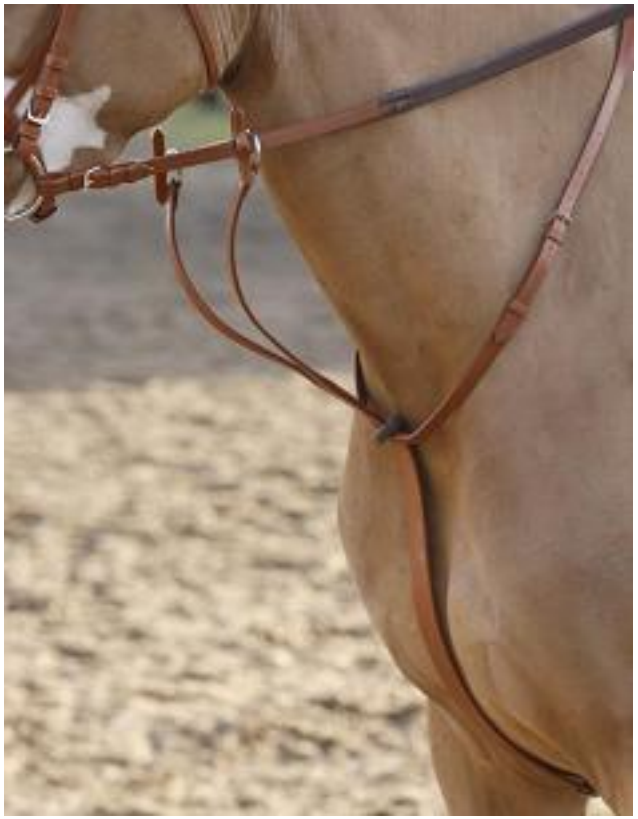

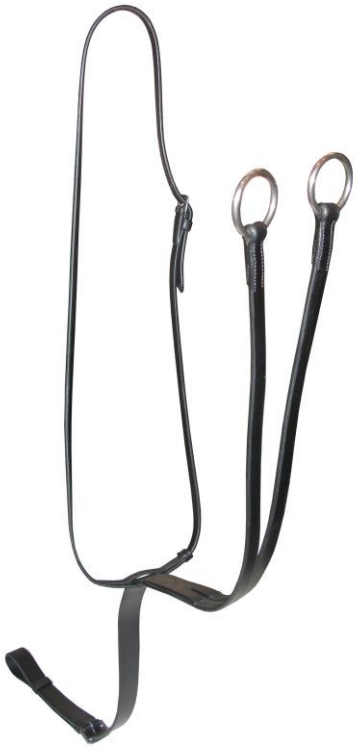

What type of martingale is this?

14.

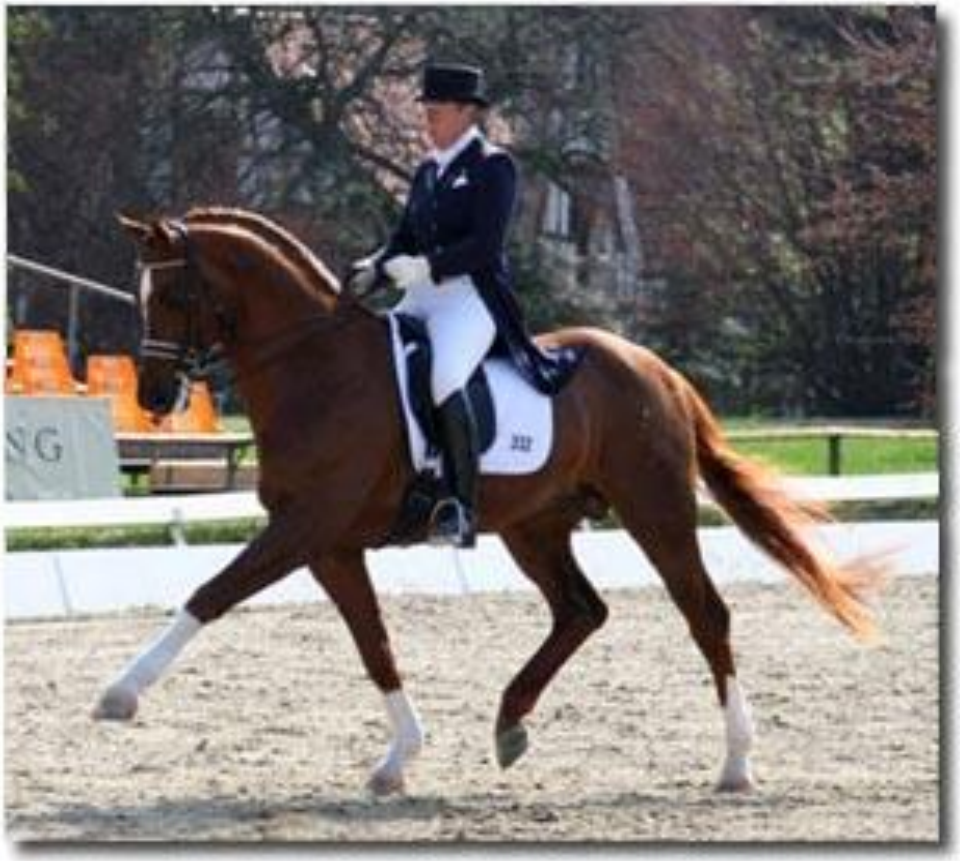

What gait is this?

15.

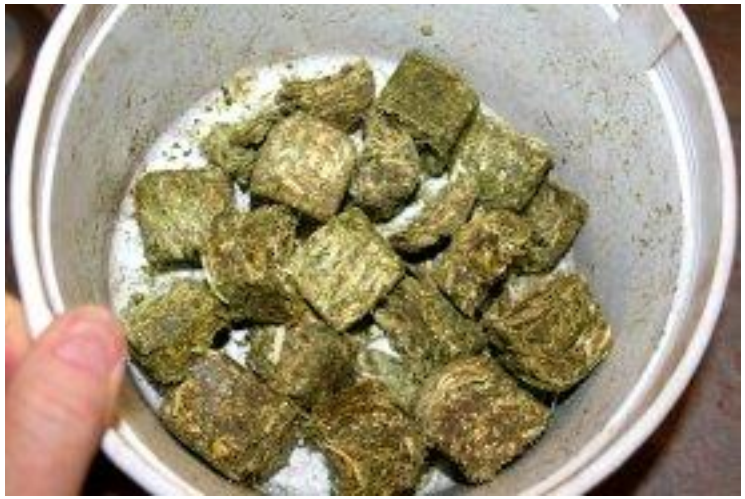

What FORM of hay is this?

16.

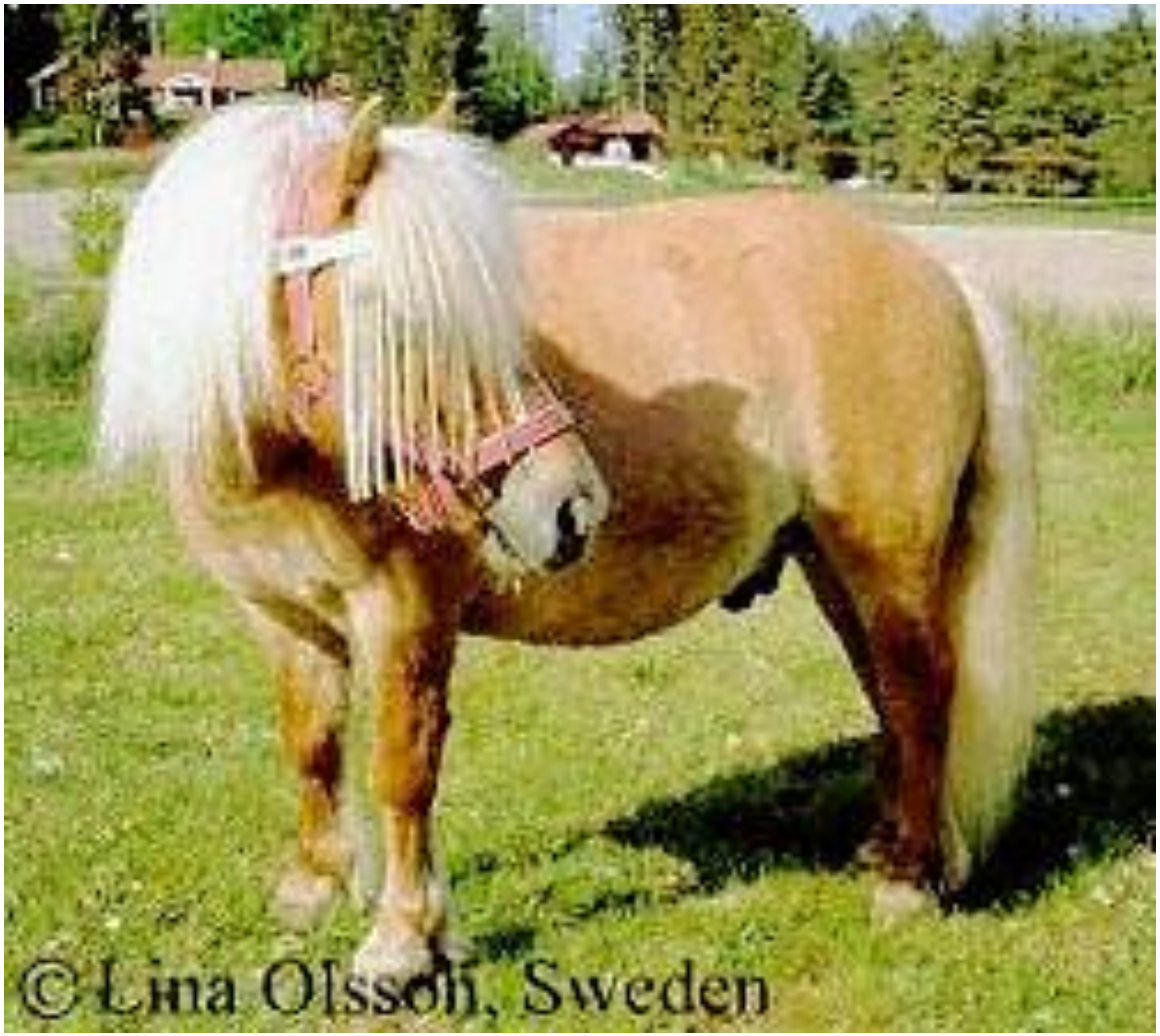

What pony breed is this?

17.

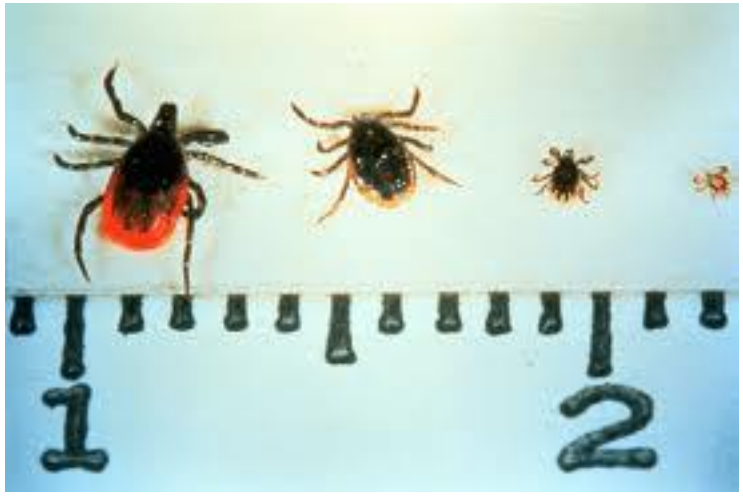

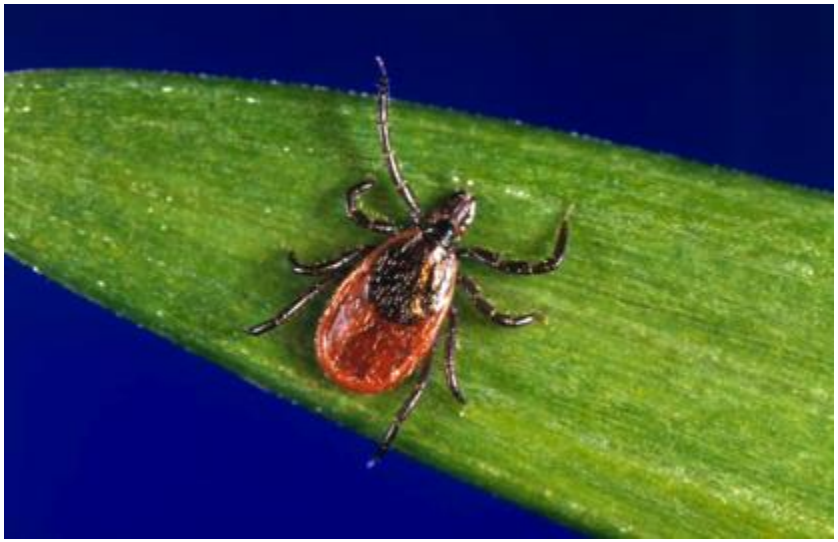

What bacterial disease is carried by this parasite?

18.

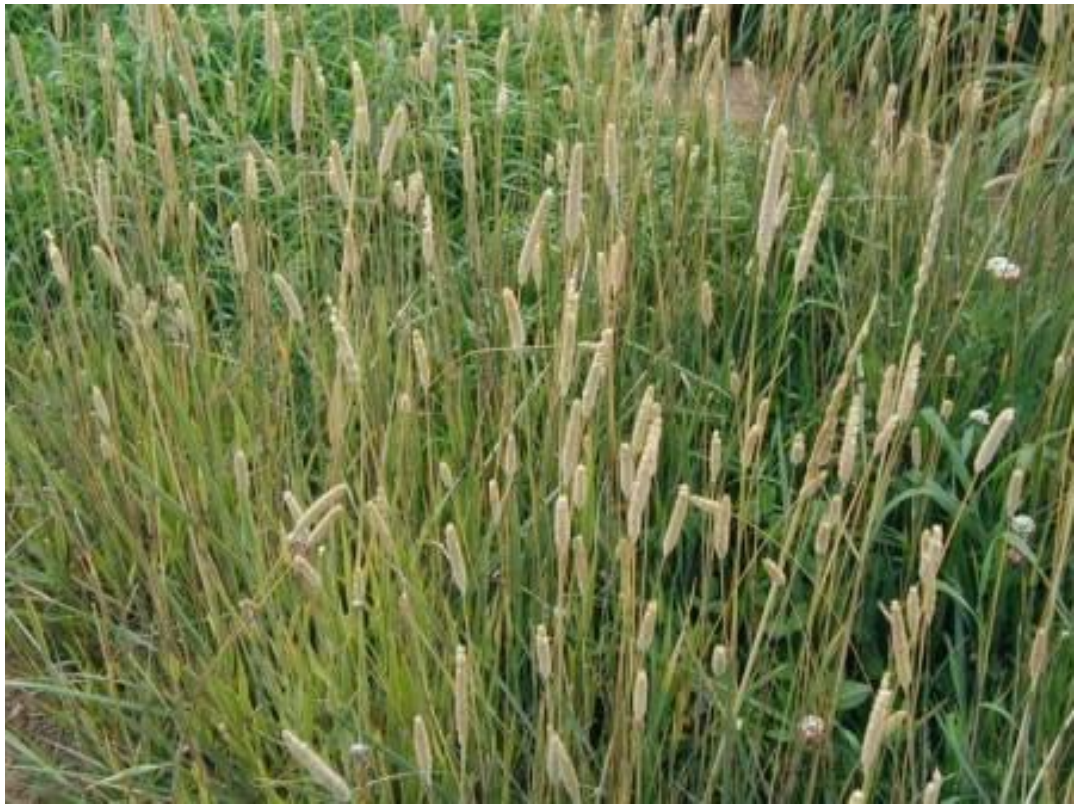

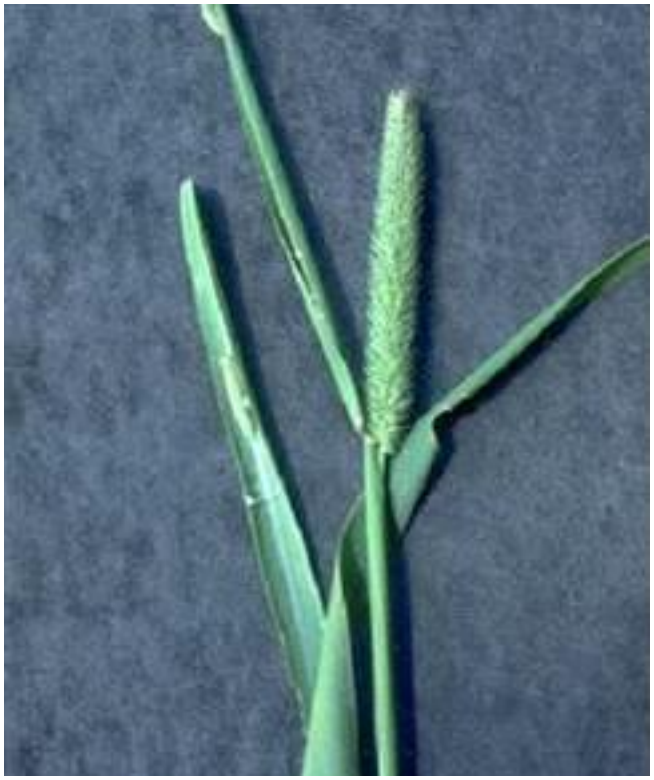

What type of grass is this?

19.

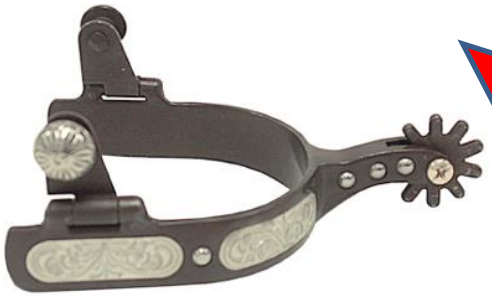

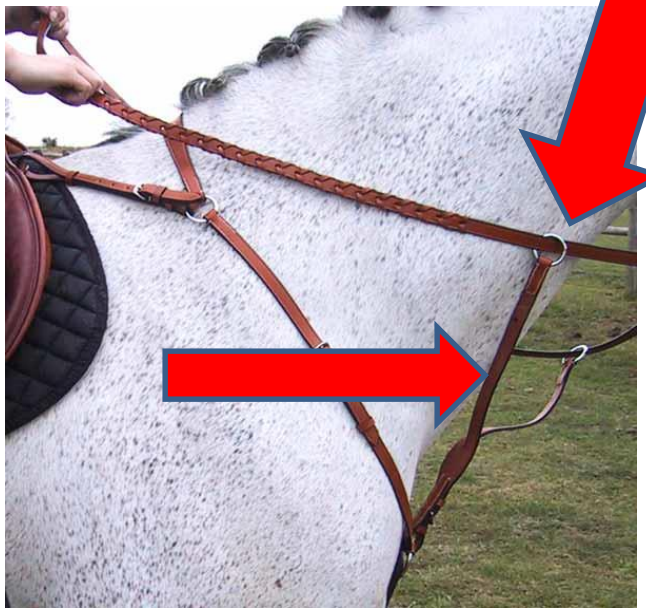

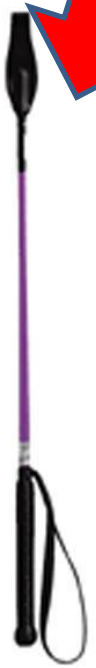

Give the term for this group of riding aids.

20.

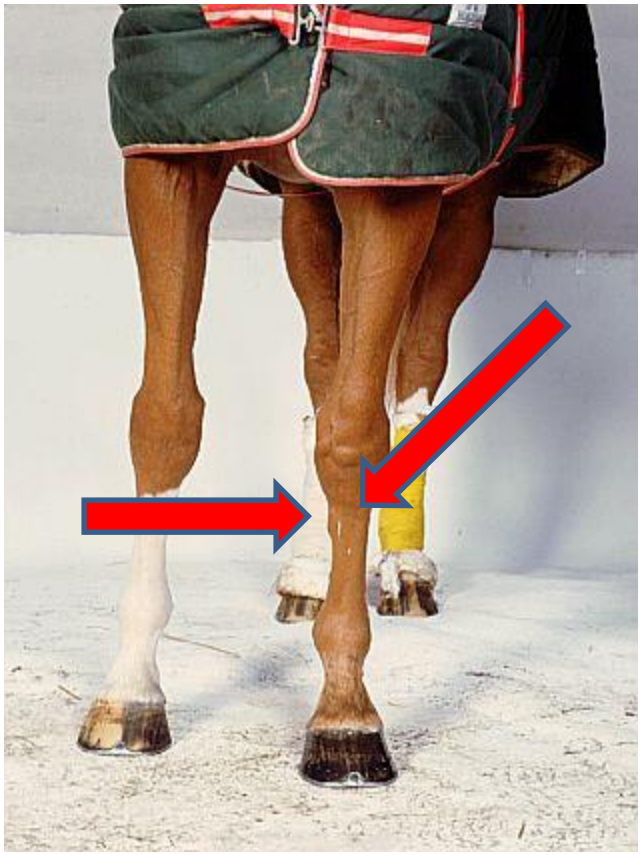

What is this hard bump on the inside of this horse’s leg just below the knee on the inside of the cannon?

21.

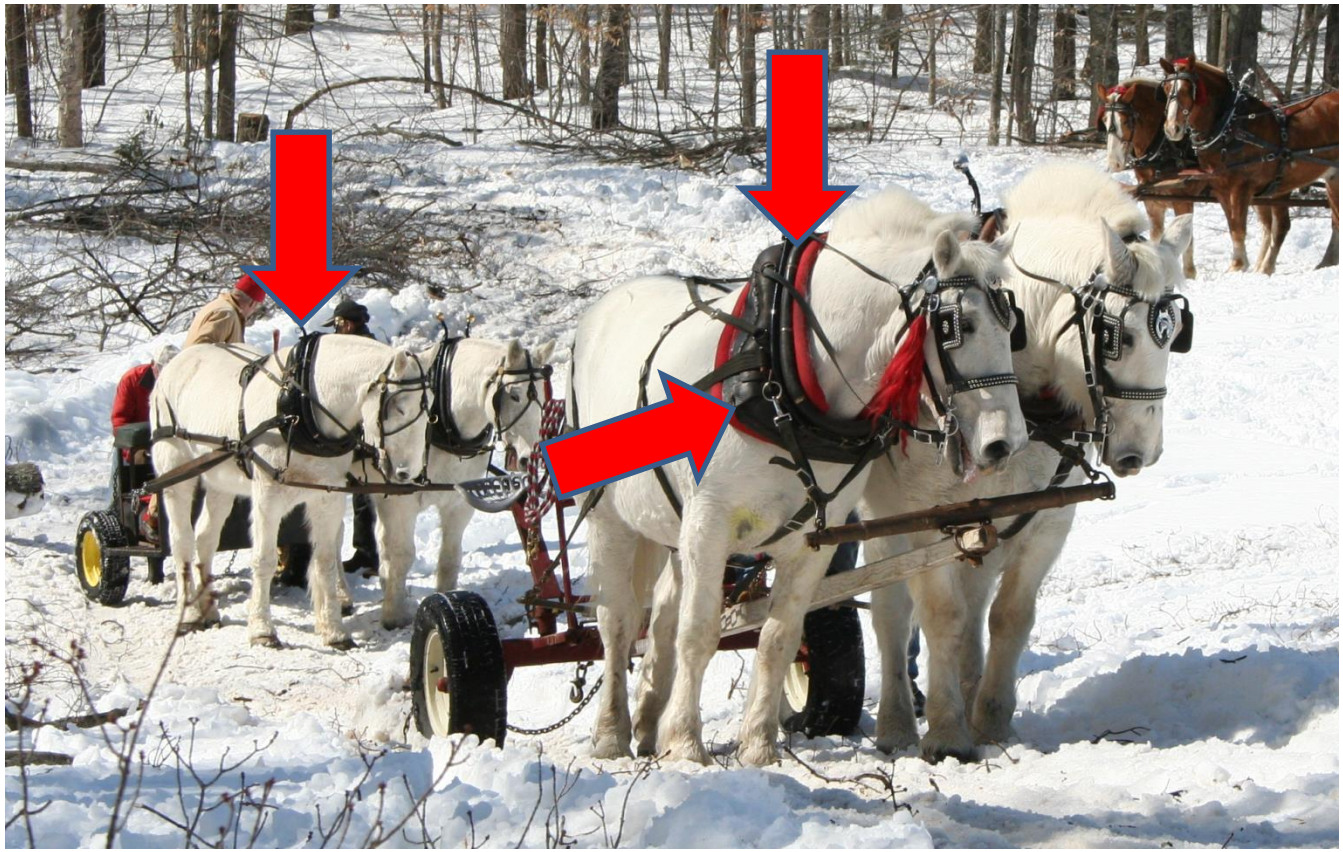

Name the harness part indicated by the arrows.

22.

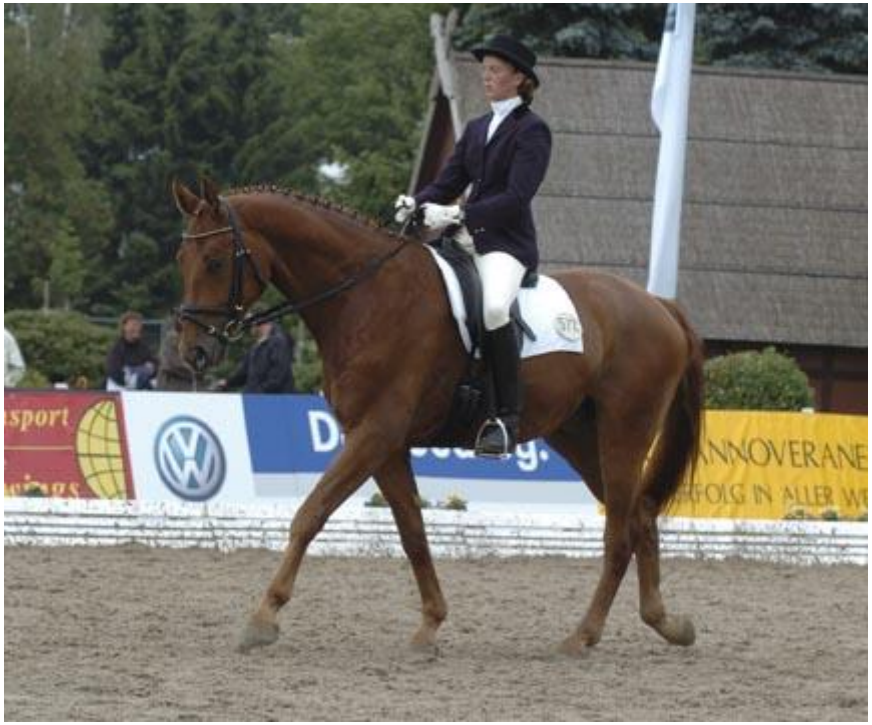

What gait is seen here?

23.

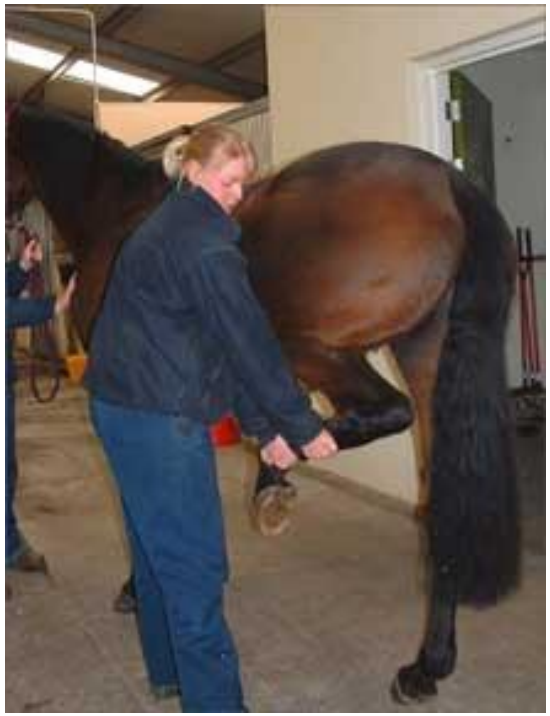

What is the purpose of the flexion test shown below?

24.

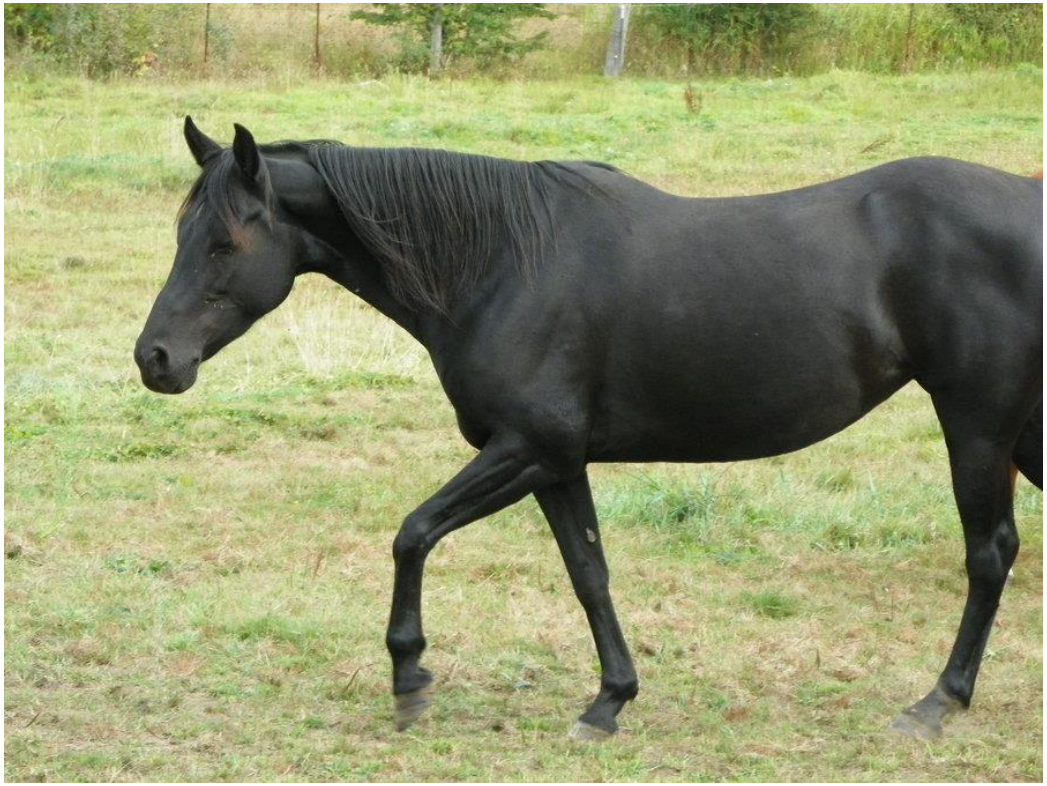

Name this color often mistaken for black. It has some brown hairs visible in the muzzle, flanks or legs.

25.

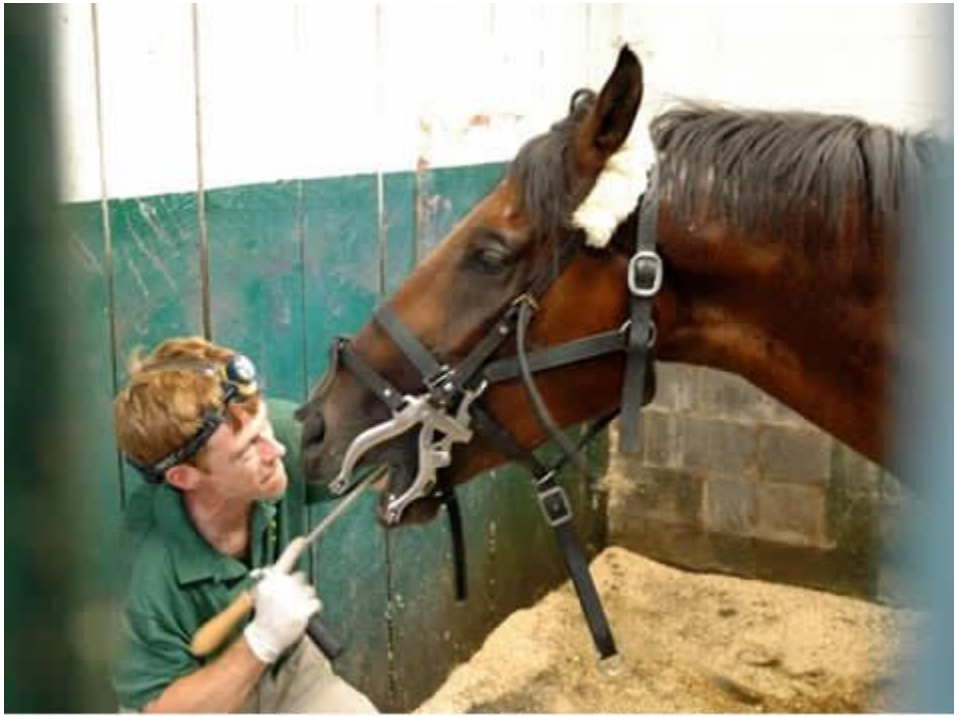

Name this dental procedure used to remove sharp points from molar teeth.

End of slides, Judging is next for all ages

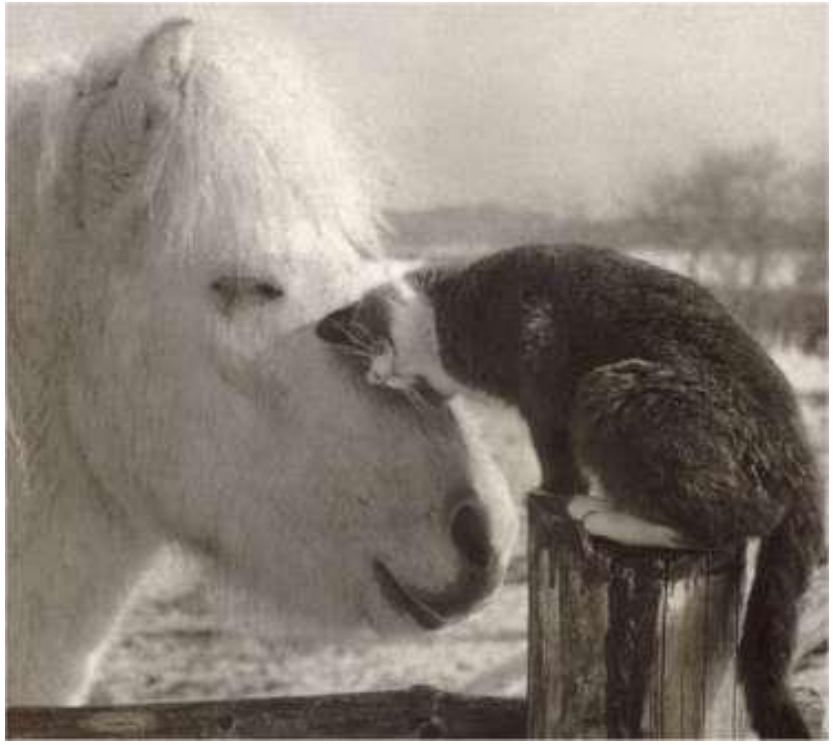

Your Judging is a class of Quarter Horse Geldings.

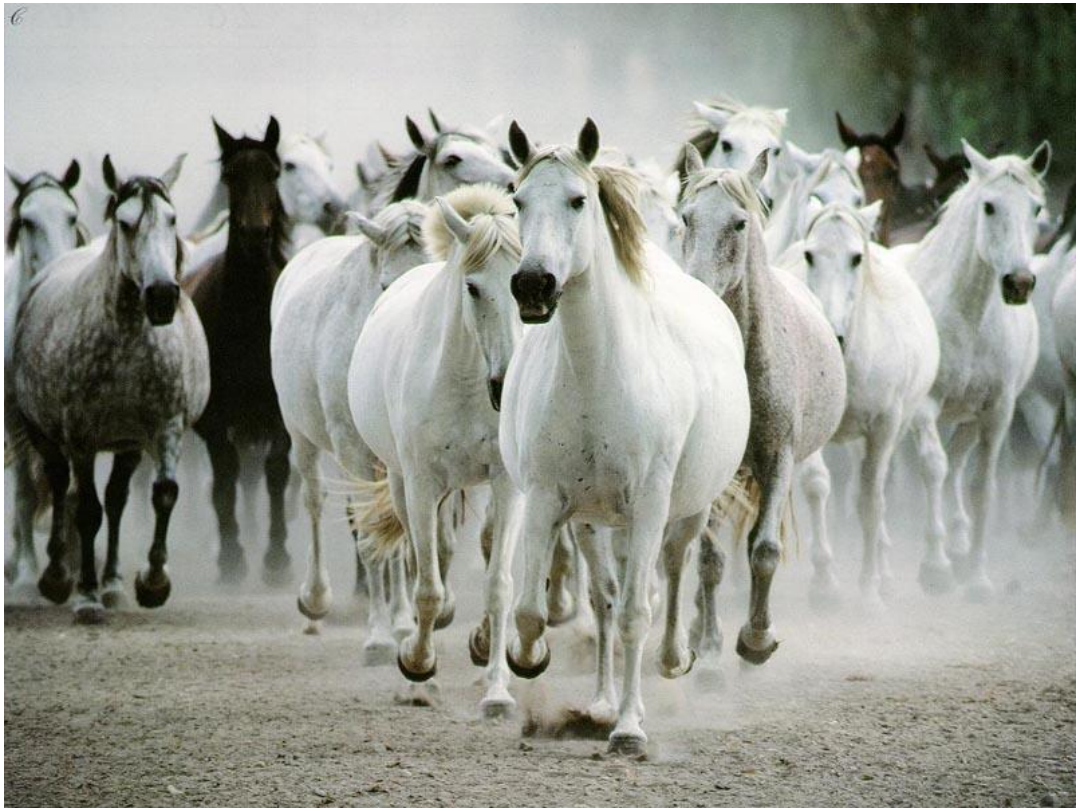

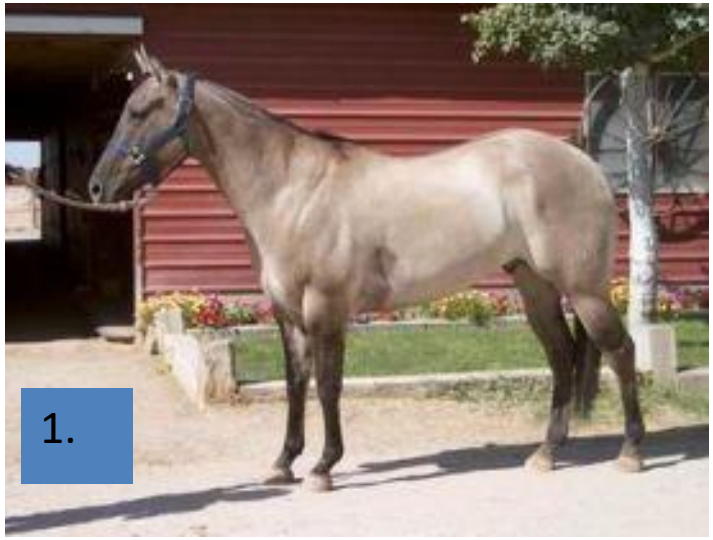
1.

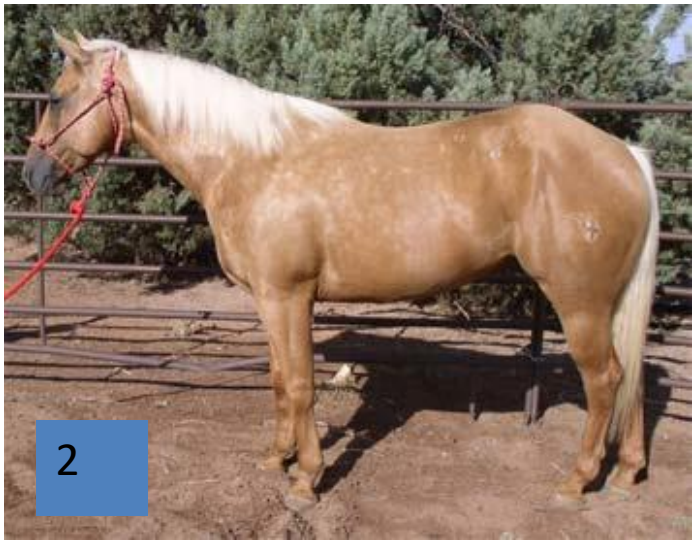
2

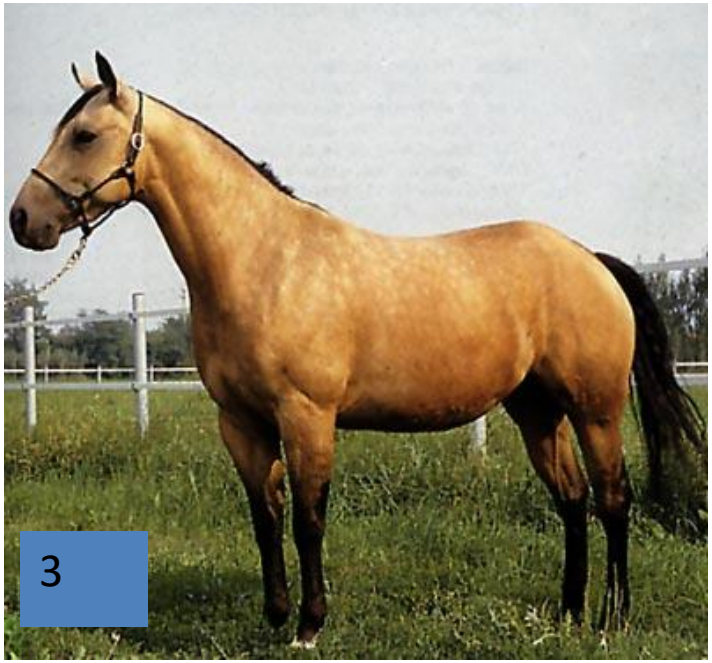
3

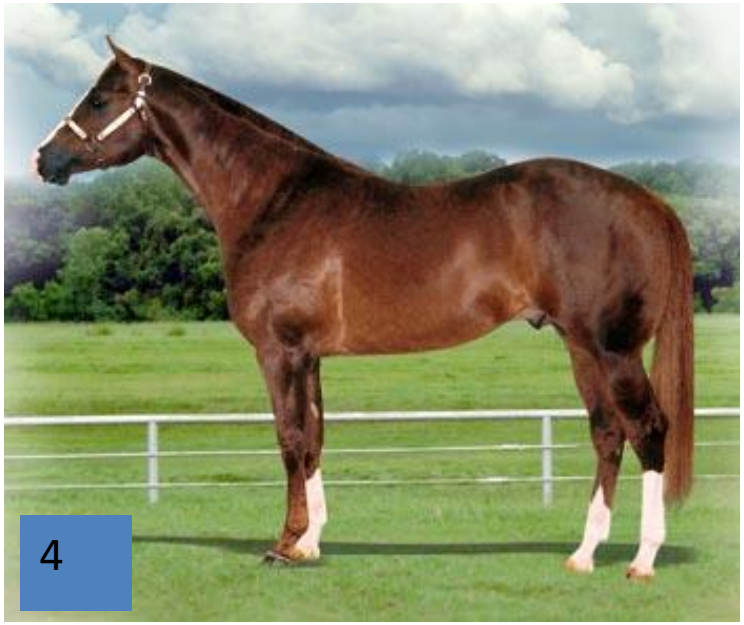
4

Answers are on the next slide, no peaking until you have answered everything in your age category ☺

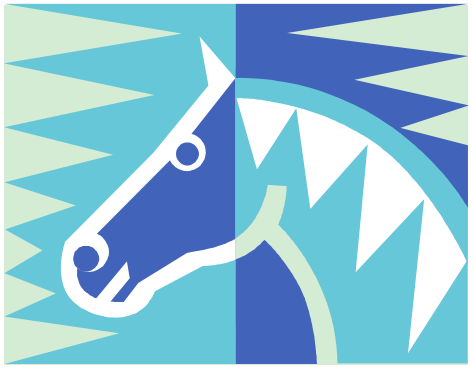

Slide Answers

1. A (sweat scraper) 1-10 should be answered with a LETTER
2. C (Percheron)
3. C (shipping)
4. B (stirrup)
5. A (canon)
6. A (skirt)
7. C (Dun)
8. C (Pinto)
9. A (sole)
10. A (snaffle) This is the last Cloverbud/Junior Slide. The following slides should be answered with a word.
11. Polo
12. Rasp
13. Running martingale
14. Trot (extended trot)
15. Hay cubes
16. Shetland
17. Lyme Disease
18. Timothy
19. Artificial
20. Splint
21. Harness
22. Walk
23. Lameness exam or pre-purchase exam (determine soundeness)
24. Brown
25. Floating

Judging answer: Correct Placing 4 -3- 2- 1